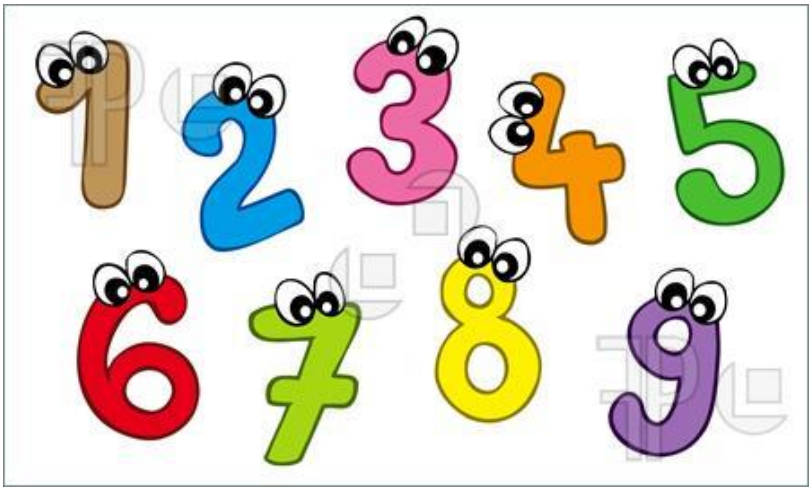

Οι αριθμοί
(6-10)

Όνομα .....

ΑΝΝΑ-ΜΑΡΙΑ ΜΙΧΑΗΛΙΔΟΥ

Δείξε τον αριθμό 6.

6

9

6

P

p

6

9

9

6

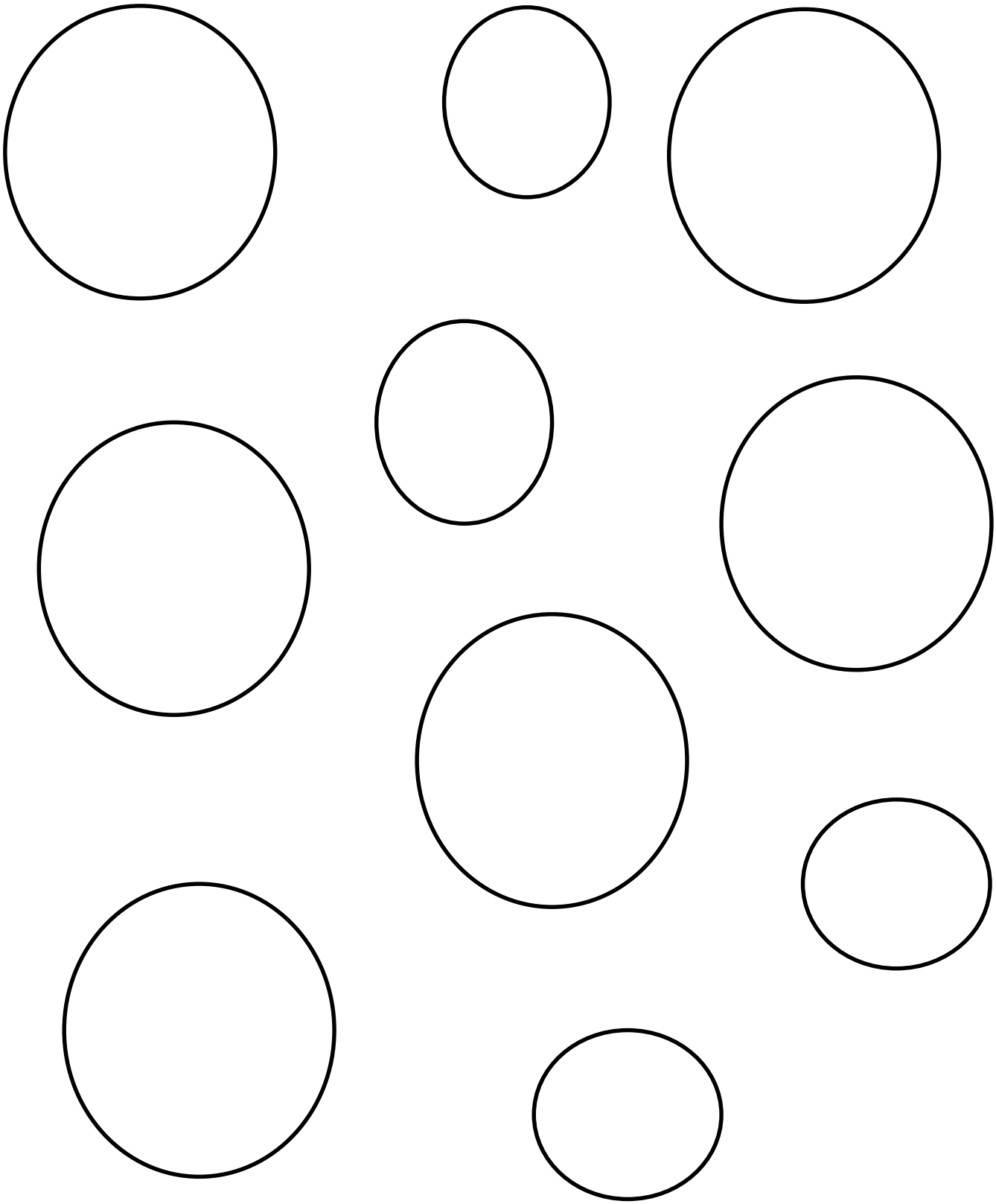

Μέτρησε και δείξε μόνο 6 κύκλους.

Γράψε τον αριθμό 6 πολλές φορές, σε ένα κομμάτι χαρτί.

6.....

6.....

6.....

6.....

6.....

6.....

Δείξε τον αριθμό 7.

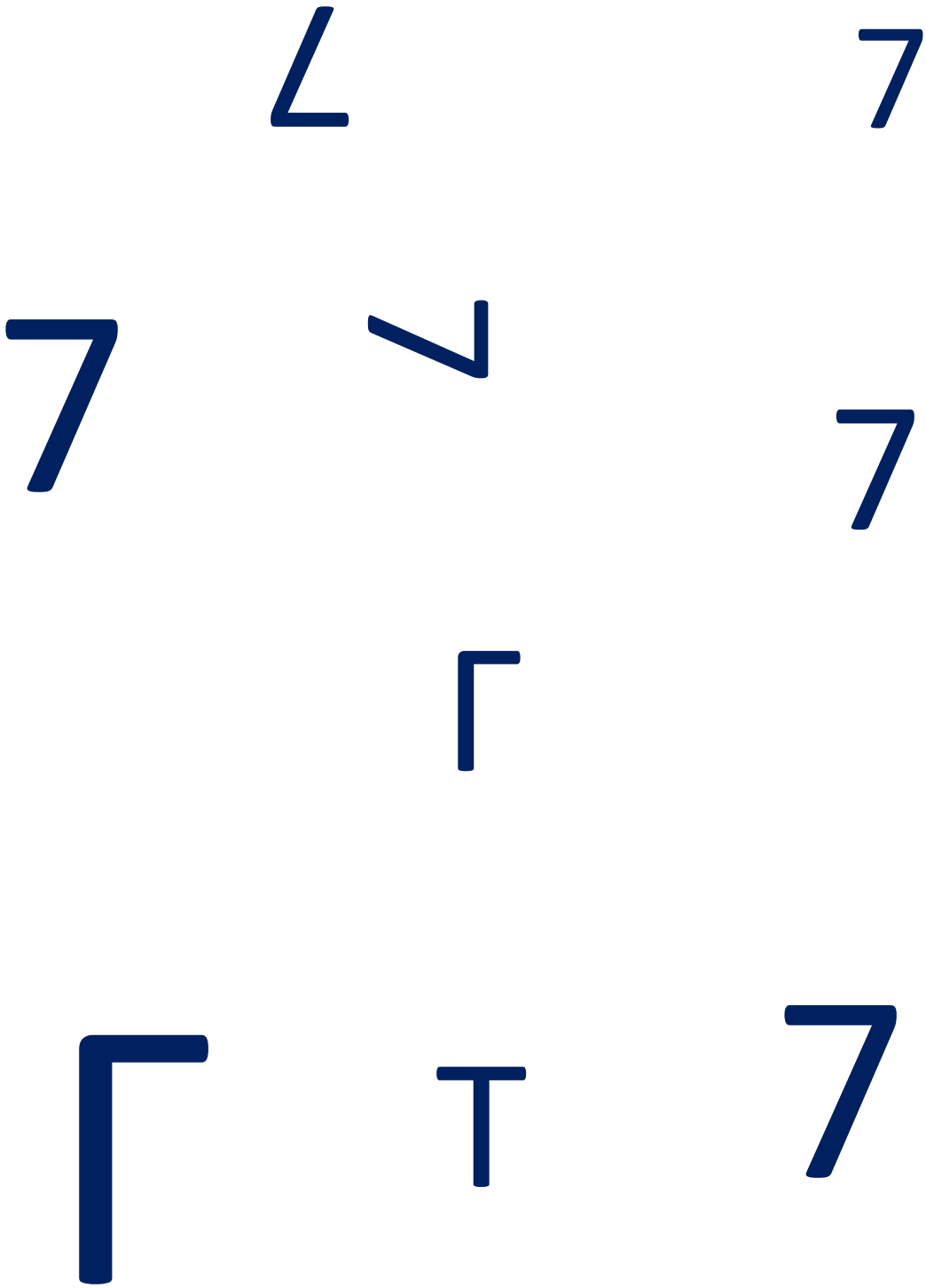

Μέτρησε και δείξε 7 κύκλους.

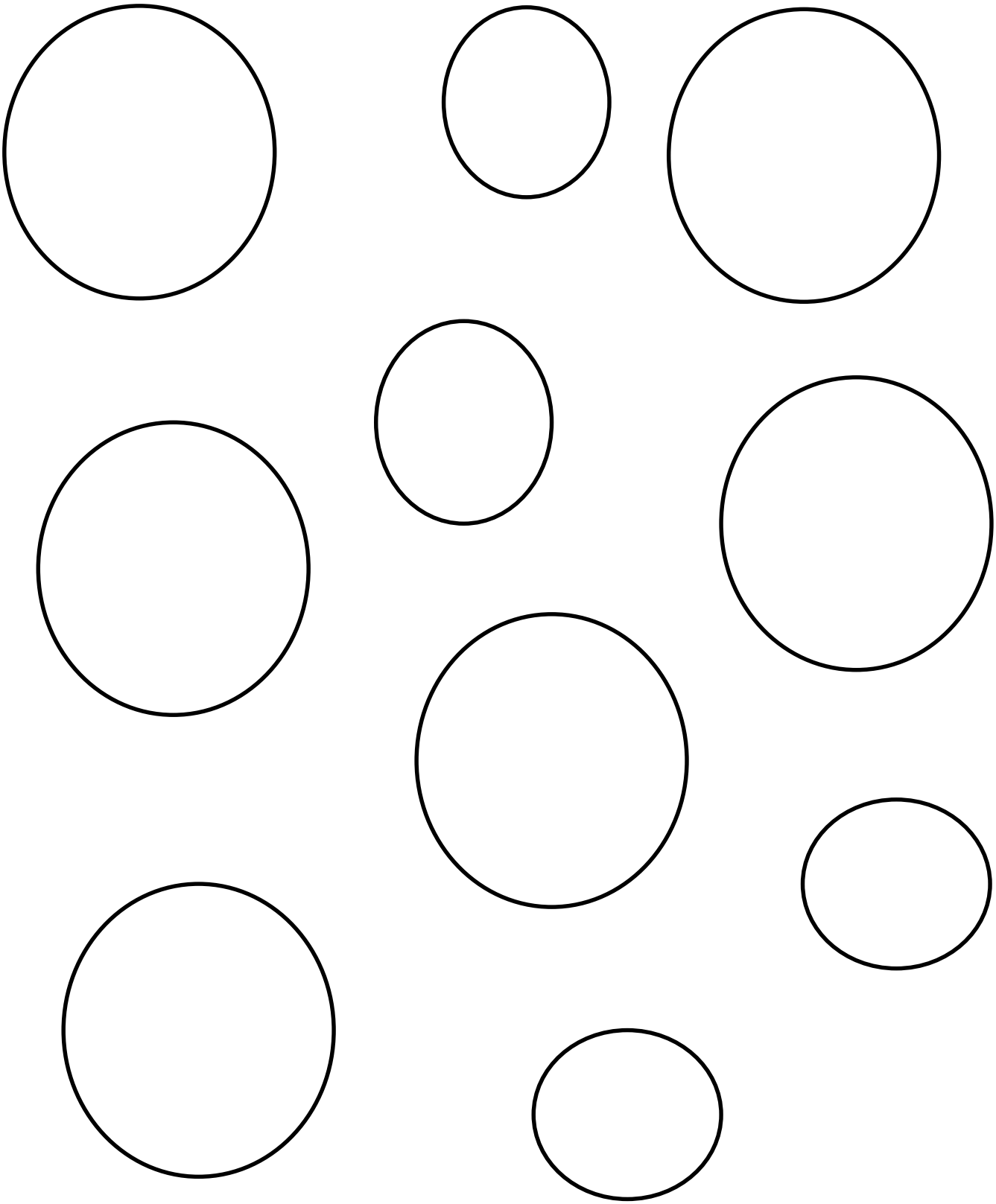

Γράψε τον αριθμό 7 πολλές φορές, σε ένα κομμάτι χαρτί.

7.....

7.....

7.....

7.....

7.....

7.....

7.....

7.....

Δείξε τον αριθμό 8.

8

8 ε ∞

∞ ω ε

8 8 8

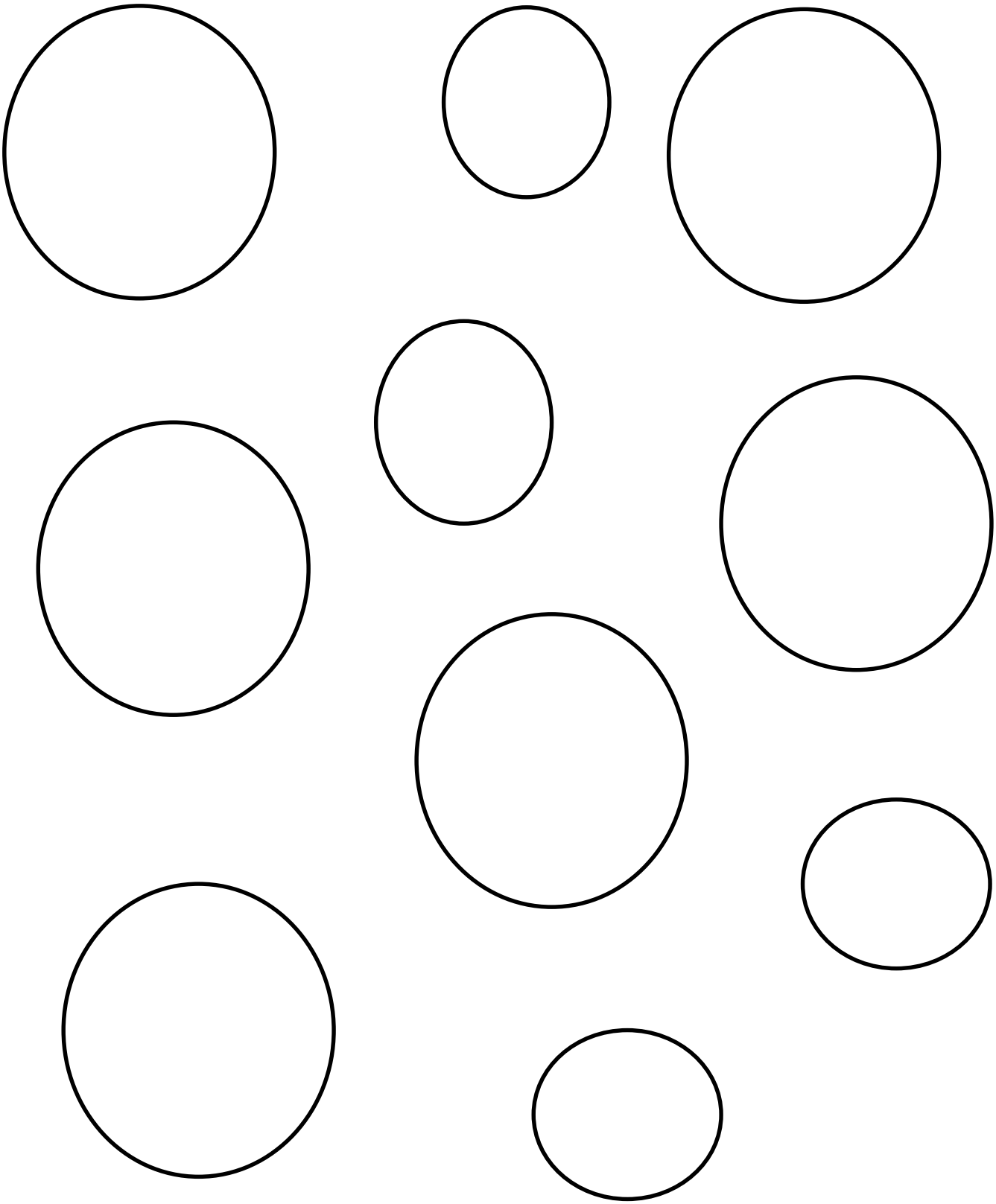

Μέτρησε και δείξε 8 κύκλους.

Γράψε τον αριθμό 8 πολλές φορές, σε ένα κομμάτι χαρτί.

8

8

8

8

8

8

8

8

Δείξε τον αριθμό 9.

ρ 9 ρ

6 9 Ρ

ρ 6 κ

9 9 9

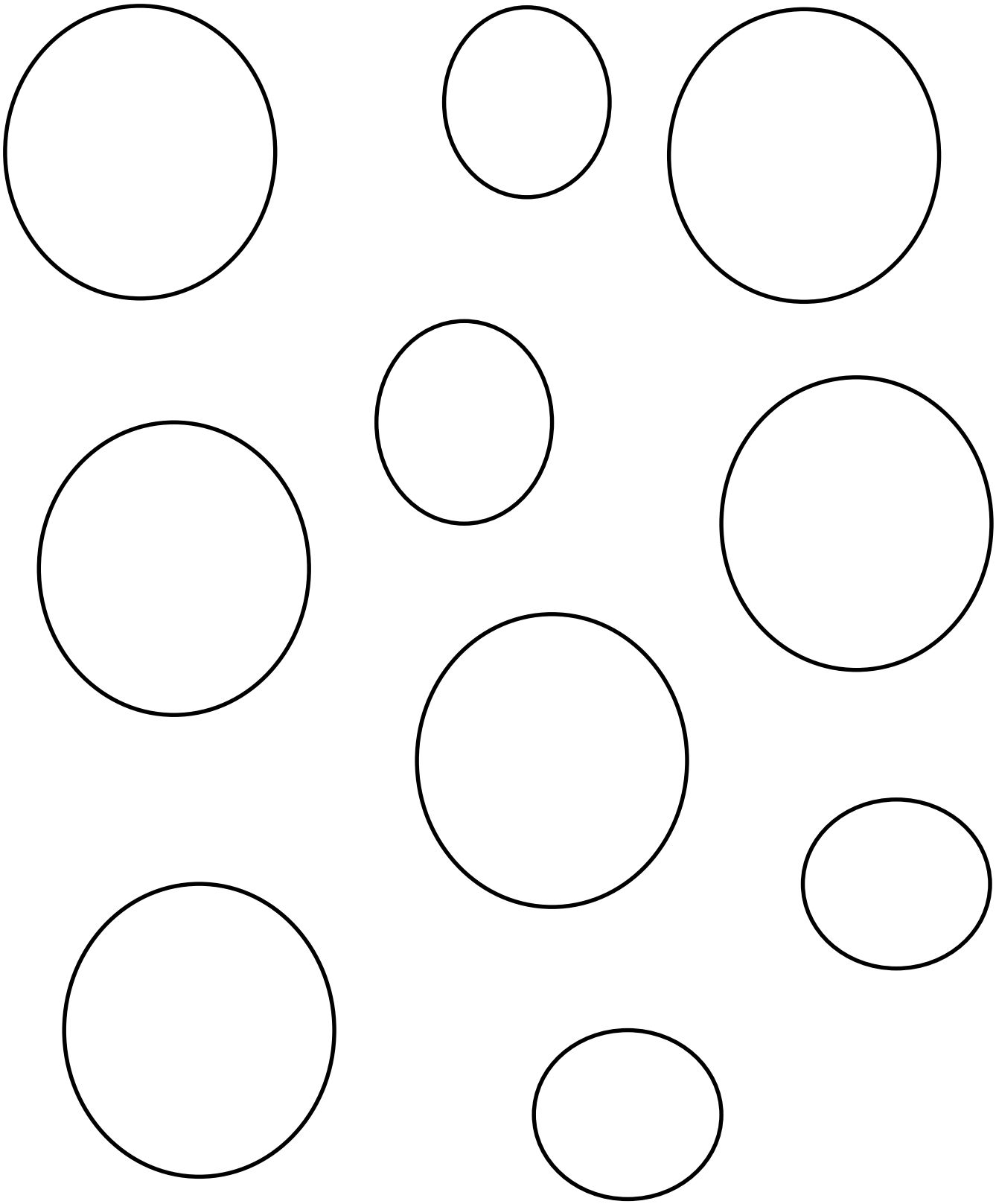

Δείξε μόνο 9 κύκλους.

Γράψε τον αριθμό 9 πολλές φορές, σε ένα κομμάτι χαρτί.

9.....

9.....

9.....

9.....

9.....

9.....

9.....

9.....

Δείξε τον αριθμό 10.

0 10

10 1

0 1 10

10 01

10

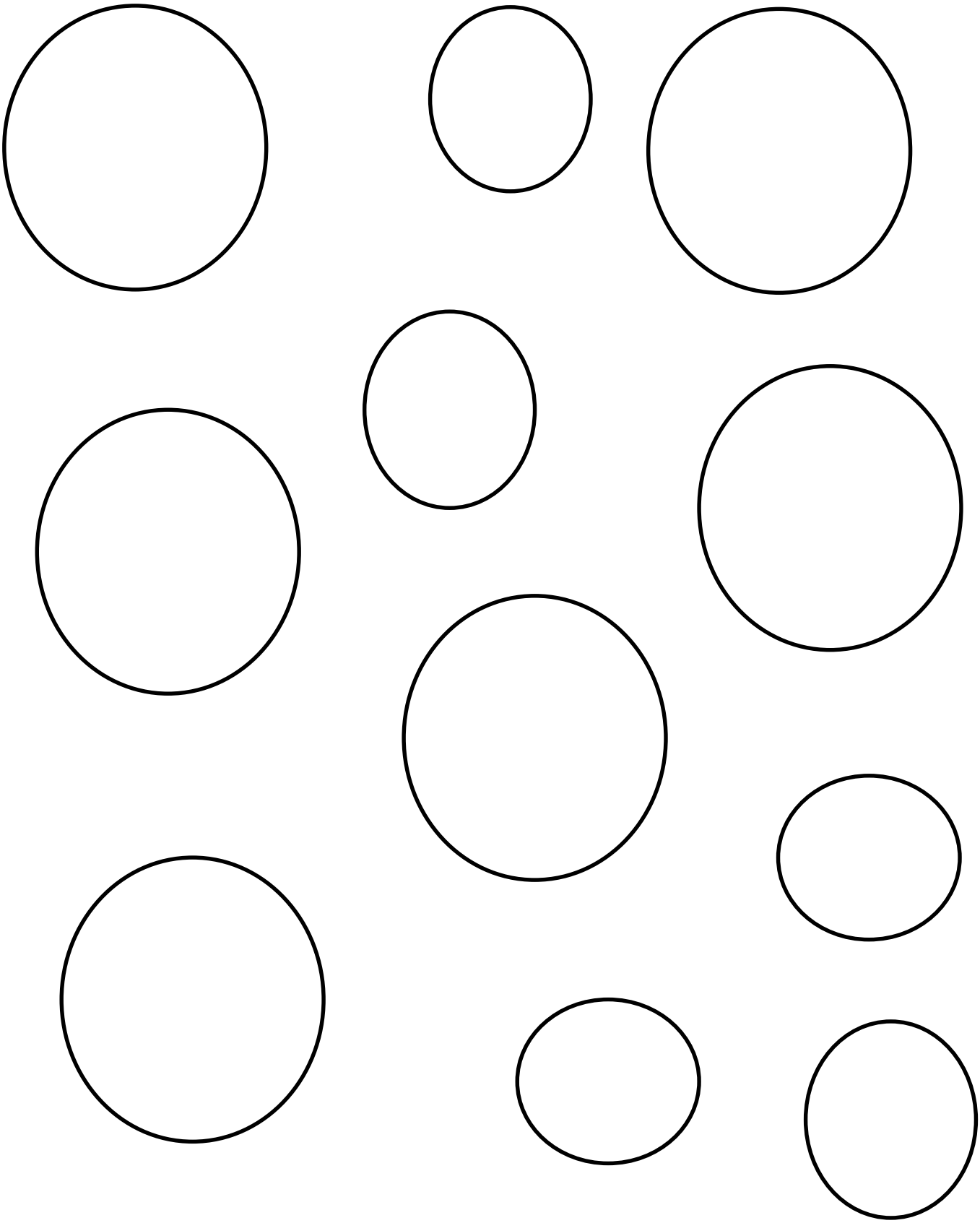

Μέτρησε μόνο 10 κύκλους.

Γράψε τον αριθμό 10 πολλές φορές, σε ένα κομμάτι χαρτί.

10.....

10.....

10.....

10.....

10.....

10.....

10.....

10.....